Year 5 Maths Addition and Subtraction Workbook

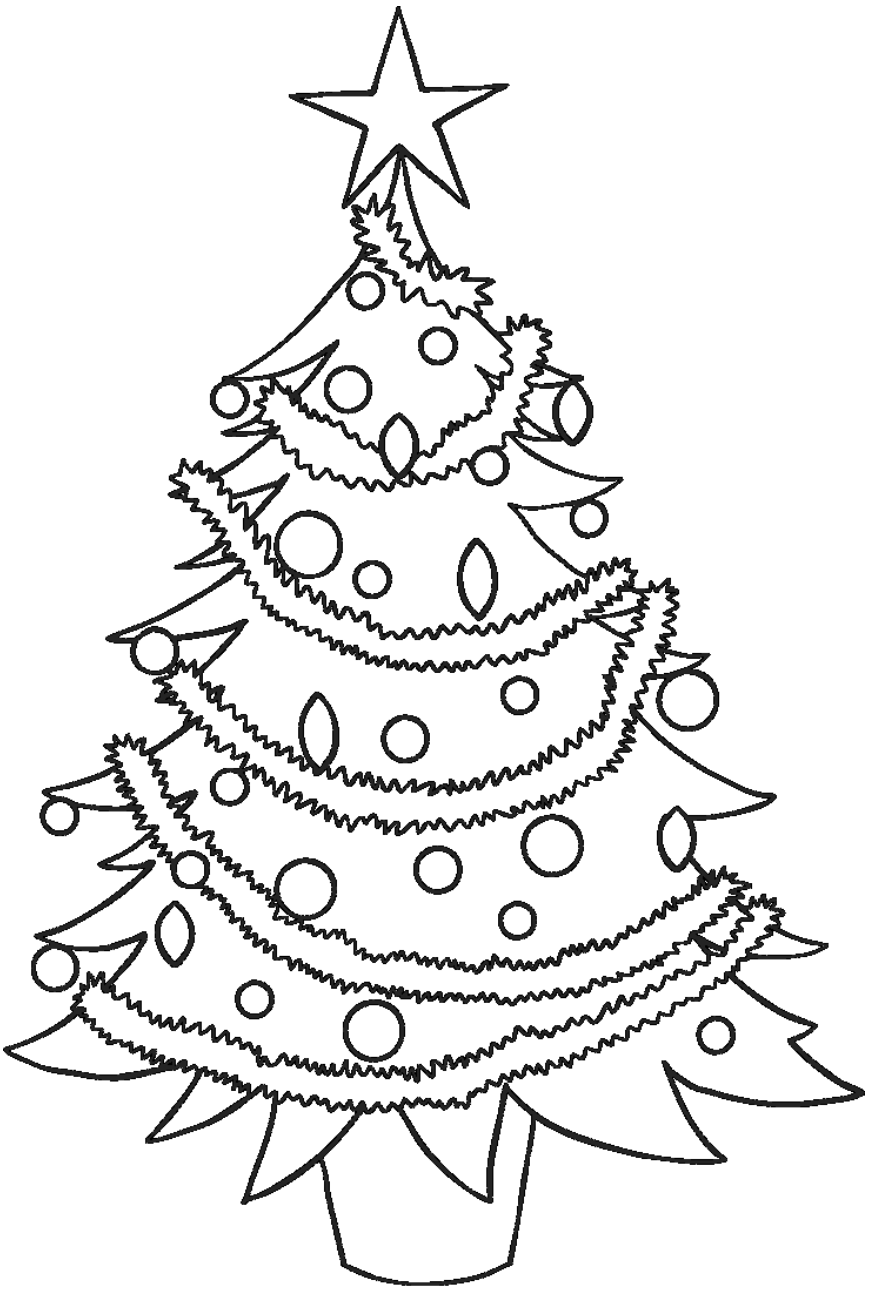

Year 5 Maths Addition and Subtraction Workbook

Year 5 Programme of Study – Addition and Subtraction

Statutory Requirements	Worksheet	Page Number	Notes
Add and subtract whole numbers with more than 4 digits, including using formal written methods (columnar addition and subtraction).	Addition with 5 digit numbers Subtraction with 5 digit numbers	3 4	
Add and subtract numbers mentally with increasingly large numbers.	Mental Maths Adding Worksheets Subtracting Multiples of 1000 Adding Multiples of 1000 Mental Calculations Challenge	5 - 6 7 8 9 - 10	
Use rounding to check answers to calculations and determine, in the context of a problem, levels of accuracy.	Using Rounding to Check Answers Rounding in Context	11 12 - 13	
Solve addition and subtraction multi-step problems in contexts, deciding which operations and methods to use and why.	Spend Your Lottery Winnings Multi-Step Addition and Subtraction Problems	14 - 15 16 - 17	

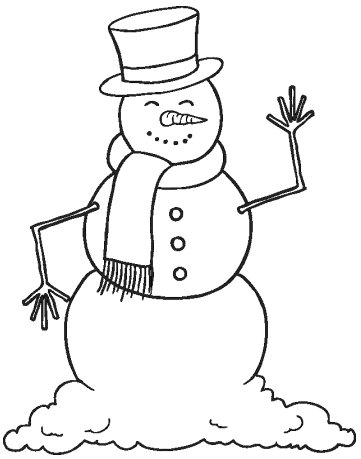

Addition With 5 Digit Numbers

1. 56833
+ 44105

2. 68640
+ 28360

3. 92195
+ 17742

4. 28446
+ 55824

5. 68586
+ 75019

6. 94929
+ 68567

7. 84658
+ 85858

8. 71778
+ 88411

9. 34522
+ 45861

10. 99394
+ 46453

11. 98584
+ 52426

12. 16373
+ 26611

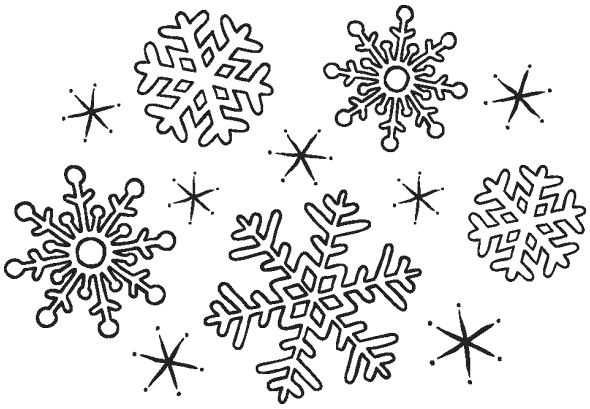

twinkl.co.uk

Subtraction With 5 Digit Numbers

1. 74321
   − 13934

2. 52413
   − 23120

3. 85232
   − 71401

4. 32653
   − 18341

5. 53145
   − 32672

6. 46581
   − 13623

7. 85913
   − 33575

8. 29314
   − 13023

9. 25521
   − 12014

10. 91789
    − 58816

11. 73471
    − 64342

12. 76743
    − 62102

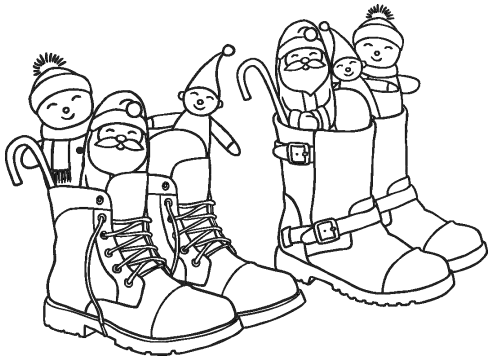

twinkl.co.uk

Mental Maths Adding Worksheet 1

Read the problems and add the answer in your head.

1. Add together 40p, 70p and 30p.

2. What is the total of 15, 19 and 23?

3. Lauren was given some money for her birthday. Her brother gave her £2.50, her sister gave her £1.00 and her grandma gave her £4.50. How much did she get in total?

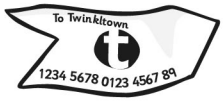

4.

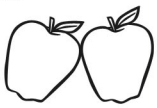

Omar collects 68 bus tickets and 34 train tickets. How many tickets does he have in total?

5. Caroline has 2 bags of apples. One bag has 13 red apples in and the other bag has 24 green apples. How many apples does she have in total?

6. What is the sum of 38, 20 and 87?

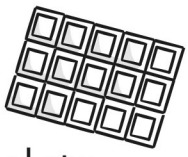

7. Samir buys three chocolate bars. A Mars that costs 62p, a Snickers that costs 59p and a Milky Way that costs 70p. How much did he spend in total?

8. A teacher gives out 16 pencils on Monday, 22 on Tuesday and 29 on Thursday. How many pencils did she give out in total?

9. How much is 84p plus 39p plus 47p?

10. Three sacks of potatoes were delivered to a shop. They weighed 18kg, 35kg, 27kg. How much did they weigh in total?

twinkl.co.uk

Mental Maths Adding Worksheet 2

Read the problems and add the answer in your head.

1. Hannah has 58p and Max has 74p. How much do they have in total?

2.

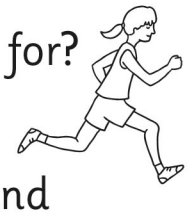

Jenny runs for 46 seconds and Ali runs for 73 seconds. What was the total time they ran for?

3. A shop has 78 ripe plums and 22 rotten ones. How many plums are there altogether?

4. What is the total when 72 is added to 38?

5.

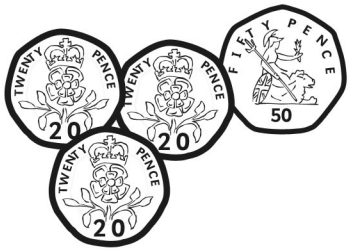

Mohamed finds 73p on his way to school and 12p on his way home from school. How much did he find in total?

6. Tarek collects drawings of owls. He has 24 drawings and his friend gives him 16. How many drawings does he have all together?

7. There are 32 children in one class and 28 children in another. What is the sum of the children in both classes?

8. Scott has 39p and Robert has 84p. What is the total amount of money?

9. Ashton gets 59p pocket money. She then finds 65p under her bed. How much does she have in total?

10.

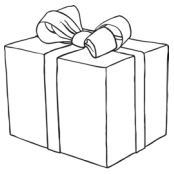

What is the total when 34 is added to 49?

twinkl.co.uk

Subtracting Multiples of 1000

1. 6438 - 3000 =

2. 3049 - 2000 =

3. 9823 - 5000 =

4. 6234 - 4000 =

5. 7905 - 6000 =

6. 4369 - 2000 =

7. 6099 - 3000 =

8. 2997 - 2000 =

9. 7804 - 6000 =

10. 9993 - 5000 =

11. 8661 - 8000 =

12. 6880 - 5000 =

13. 4820 - 2000 =

14. 6713 - 4000 =

15. 9778 - 9000 =

16. 11 052 - 5000 =

17. 17 993 - 7000 =

18. 55 702 - 6000 =

19. 89 362 - 3000 =

20. 203 905 - 4000

21. 194 641 - 9000 =

22. 501 785 - 3000

23. 73 043 - 3000 =

24. 604 234 - 4000 =

25. 70 382 - 5000 =

26. 652 802 - 6000 =

27. 91 863 - 7000 =

28. 600 788 - 9000 =

29. 80 261 - 7000 =

30. 1 000 000 - 10 000 =

Challenge

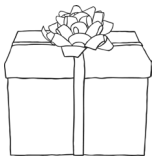

Can you subtract 2002, 3030 or 4400 or other multiples of 1001, 1010 or 1100 from some of the questions? What about multiples of 10 000?

Adding Multiples of 1000

1. 2358 + 2000 =

2. 4829 + 3000 =

3. 8083 + 4000 =

4. 3850 + 5000 =

5. 7862 + 3000 =

6. 3409 + 4000 =

7. 6749 + 2000 =

8. 5597 + 4000 =

9. 1006 + 8000 =

10. 385 + 7000 =

11. 8763 + 2000 =

12. 9015 + 3000 =

13. 6530 + 3000 =

14. 1165 + 8000 =

15. 4708 + 4000 =

16. 11 666 + 8000 =

17. 13 647 + 5000 =

18. 28 902 + 9000 =

19. 29 023 + 4000 =

20. 300 456 + 6000 =

21. 156 982 + 4000 =

22. 289 505 + 8000 =

23. 56 903 + 9000 =

24. 707 034 + 3000 =

25. 38 892 + 7000 =

26. 579 902 + 8000 =

27. 79 672 + 6000 =

28. 399 084 + 7000 =

29. 60 271 + 4000 =

30. 996 000 + 6000 =

Challenge

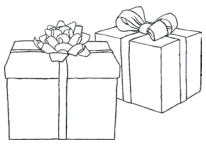

Can you add 2002, 3030 or 4400 or other multiples of 1001, 1010 or 1100 to some of the questions? What about multiples of 10 000?

Mental Calculations Challenge

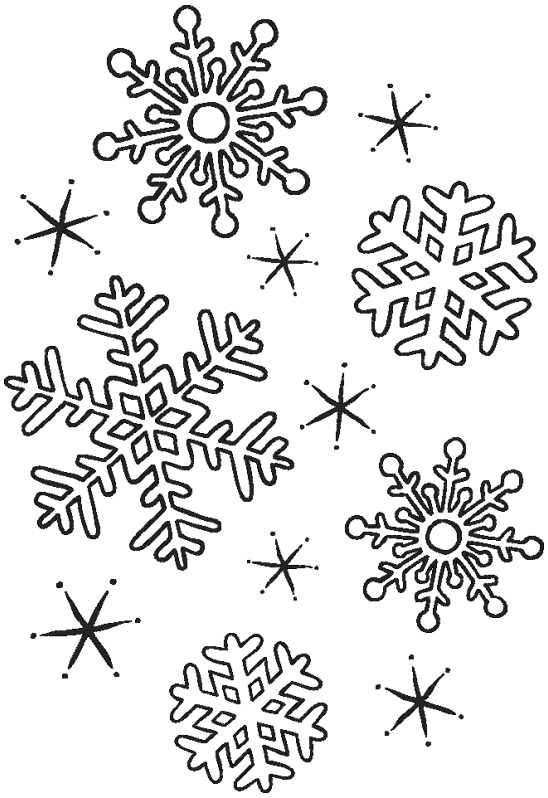

Look at the varied addition and subtraction calculations below and work your way through them. See how many points you can score. You could play against others or set yourself a time limit.

Scoring system:

Score 2 points for every correct answer achieved after using a written method of calculation.

Score 0 points for any incorrect answer achieved after using a written method of calculation.

Score 3 points for every correct answer achieved after a mental calculation

Score 1 point for each incorrect answer achieved after using a mental calculation.

1. 68 + 45 + 17 =

2. 14.6 + 6.14 =

3. 78 - 53 =

4. 42 + 43 + 44 =

5. 9999 + 3 =

6. 456 – 111 =

7. 0.73 + 0.37 =

8. 100 – 0.1 =

9. 28.2 + 99 =

10. 134 + 375 =

11. 4586 – 1471 =

12. 47 001 – 59 =

13. 27 – 53 =

14. 100 000 - 10 000 =

15. 5362 + 99 =

16. 408 – 19 =

I scored _____ points.

Using Rounding to Check Answers

Round these numbers to the nearest 100 and perform a mental calculation. Decide if your answer is close enough to the answer given to suggest that it is correct.

	Calculation	Rounded Approximation	Does the original answer look correct based on rounded estimation?	Corrected Answer if necessary (You may need to recalculate)
e.g.	325.7 + 485.4 = 911.1	300 + 500 = 800	No	811.1
1.	615 + 391 = 906			
2.	872 + 211 - 1083			
3.	235.3 + 258.9 = 512.12			
4.	475.23 + 596.98 = 1172.21			
5.	4567 + 3219 = 7786			
6.	5387.3 + 2418.8 = 7806.1			
7.	4879.54 + 2712.89 = 7952.43			
8.	97433 + 87679 = 181152			

Round these numbers to the nearest ten and perform a mental calculation. Decide if your answer is close enough to the answer given to suggest that it is correct.

	Calculation	Rounded Approximation	Does the original answer look correct based on rounded estimation?	Corrected Answer if necessary (You may need to recalculate)
e.g.	456 + 242 = 698	460 + 240 = 700	Yes!	
1.	371 + 287 = 558			
2.	548 + 342 = 890			
3.	784 + 329 = 1113			
4.	234.8 + 172.9 = 307.7			
5.	896.6 + 402.7 = 1299.3			
6.	345.45 + 378. 31 = 623.76			
7.	1762.99 + 37.22 = 2100.11			
8.	4873.23 + 151.82 = 5025.05			

Rounding in Context

Rounding in context
Look at the answers to these word problems. Can you suggest what a sensible rounded answer would be and why?

Question	Calculation	Units	Rounded Answer	Reasoning
e.g. If George wants to buy a tablet that costs £112 and he has 27 weeks to save up for it – how much should he save per week?	112 ÷ 27 = 4.14811481	Pounds	£4.15	I have rounded it to the nearest actual sum of money above what he needs so he can save real money and still have enough.
1. Charlie wants to make a rope bridge in his garden. He has calculated that he will need 6 pieces of rope each 1.23 cm long. The shop sells rope by the metre – how much will he need to buy?	1.23 x 6 = 7.38			
2. There are 137 people going on the trip to zoo and each minibus can take 13 passengers. How many buses will need to be booked for the trip?	137 ÷ 13 = 10.538461			

twinkl.co.uk

3. Tina is reading a book which is 449 pages long – if she reads 17 pages a night before she falls asleep, how long will it take her to finish the book?				
4. Hamza wants to know what the population of the UK is for a quiz question. He finds out the following: England 53 124 565, Scotland 5 128 954, Wales 3 165 438, and Northern Ireland 1876031. What should the answer be in the quiz?				
5. David's dad wanted to buy him new carpet for his bedroom. First David's dad measured his bedroom and found that it was 3.25m long and 2.96m wide. Then he contacted the shop who told him that carpet was sold in square metres (m^2). How many square metres of carpet did they need?				
6. Jemma's family drive to their holiday destination. They drive until lunchtime which takes them 2 hrs 44 mins and 15 seconds. After lunch it takes another 3 hrs 12 mins and 44 seconds to reach their hotel. How long might they say the journey took if they were asked?				

Spend Your Lottery Winnings

Congratulations – You have won £1 000 000 on the lottery. Which of the following items will you buy and how much will you have left? How close can you get to spending everything? You can buy more than one of each thing!

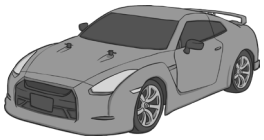

Fast Car
£49 995

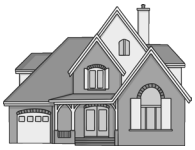

House
£459 356

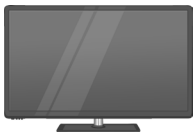

Giant TV
£2876

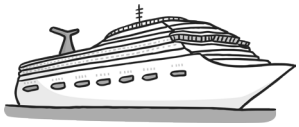

Round the World Cruise
£24 328

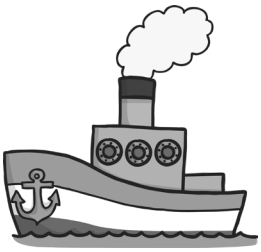

Steam Boat
£119 345

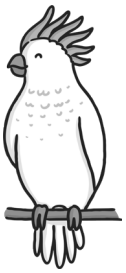

Exotic Pet
£19 875

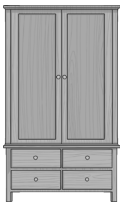

Entire wardrobe of clothes
£16 291

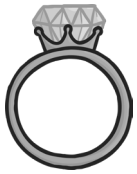

Diamond Ring
£11 853

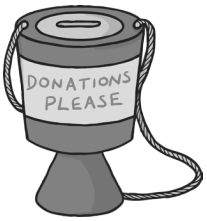

Donation to charity
£25 000

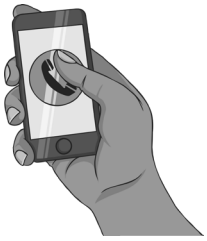

Personal Assistant for 10 years
£212 592

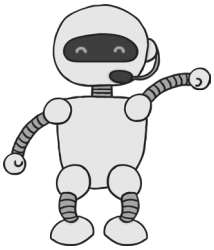

Household Robot
£37 649

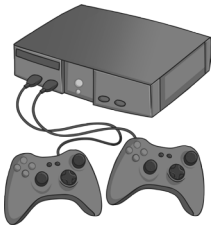

Video Games
£7842

Use this space to record your shopping list and your working and fill out the total you have remaining at the bottom.

twinkl.co.uk

Choose just one of these investment schemes below to invest your remaining money into and see what you can build it back up to in ten years. Use the grid to work out how your savings progress!

Money Remaining:

Property Investment	**High Risk Investment**	**Savings Account**
Your money doubles every 2 and half years.	Toss a coin for the end of each of the 10 years – if it is heads, double your money. If it is tails, lose half of it.	earn 5% each year in interest.
Start a Business Choose how much to invest and then roll a dice. **1** = double your investment **2** = lose it all **3** = triple your investment **4** = get your money back **5** = get half your money back **6** = get your money back plus 50%	**Stock Market Investment** For 5 years earn nothing, for the other 5 years earn 10%. This can happen in any order you like!	**Hide Your Money Under Your Mattress** Amount doesn't change!

Multi-Step Addition and Subtraction Problems

No.	Question	Calculation required (Do brackets first!)	Method	Answer
e.g.	The stadium has 25 000 seats – 11 348 adults and 2767 children come to see the game. How many empty seats are there?	25000 – (11348 + 2767) =		10 885
1.	Dorothy's family are saving money for a holiday costing £1845 – if they have already saved £490 and then raise £146 from a car boot sale, how much more do they need to save?			
2.	A study of 32 164 people found that 25 412 were right handed, 3849 were left handed and the remainder were ambidextrous (could use either hand) How many were ambidextrous?			

twinkl.co.uk

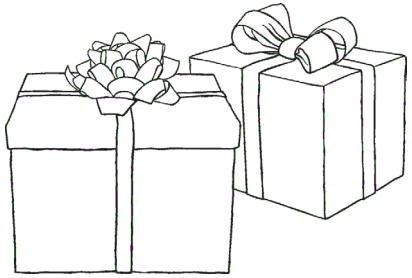

3.	The crisp factory needs to make 85 000 bags an hour. If a machine breaks down and the factory only makes 47 233 bags in one hour, how many does it need to make in the next hour to catch up?			
4.	Dave earns £19 385 a year as a bus driver and his wife earns £28 460 as a teacher. If Dave gets a pay rise of £217 a month how much less than his wife does he earn?			
5.	If Cleopatra was born in 69 BC and lived to be 39 years old – how many years ago did she die?			

twinkl.co.uk